THE VILLAGE INTERNATIONAL SCHOOL "We Nurture Dreams"

Question bank

Grade 1- Maths

Chapter 11 – Addition and Subtraction up to 99

Questions

1. Add by counting forward

   35 + 2 = -------- 76 + 4 = ----------

2. Add.

3 4	**6 5**	**4 1**
+ 1 4	**+2 0**	**+3 8**

3.

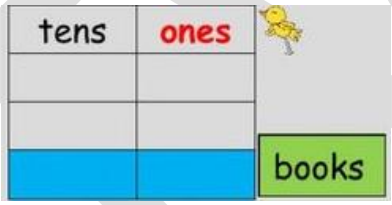

Sam has 16 books. Sinta has 3 books. How many books do they have altogether?

4. Mary has 54 pencils. And her friend gave 12 more. How many pencils does Mary have in total?

   ---------- ◯ ---------- = ----------

5. Solve.

   There are 36 .
   21 more come.
   How many in all? _____

6.

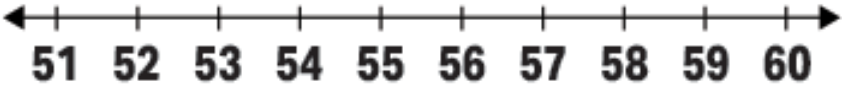

Find the sum using numberline.

52 + 5 = ☐

7. Subtract by counting backward.

35 - 2 = ---------- 64 – 4 = ----------

8. Subtract.

4 6	7 6	9 5
- 2	- 4 0	- 3 5
☐	☐	☐

9.

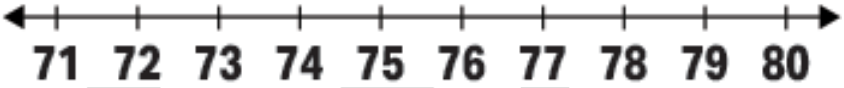

Subtract with the help of numberline.

7 8 - 4 = ----------

10. Subtract the following.

a. 12 from 49 b. 24 from 7 8

11. Solve.

There are 16 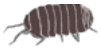 on a log.
11 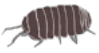 roll off.
How many 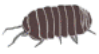 are still on the log? _____

12. Find the answer.

Toby had 26 burgers for sale in his shop. He sold 15 of them. How many did he have left?